NUMÉDINGO

LES FICHES EXERCICES

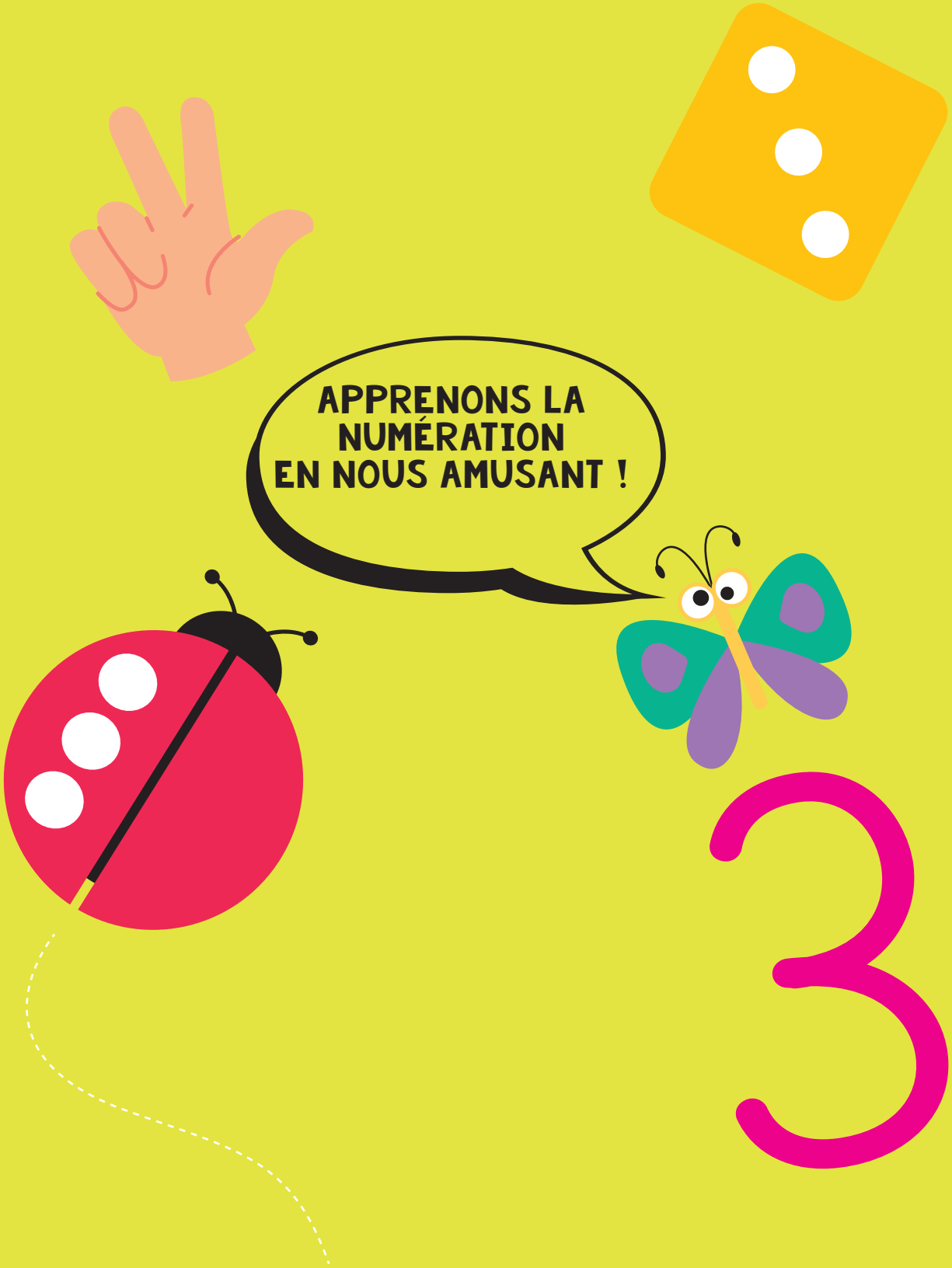

Table des matières

Les notions abordées:

Égalités 5

Suites 30

Comparaisons 37

Additions jusqu'à 6 43

Ordinal 48

Écriture des chiffres 51

Égalités

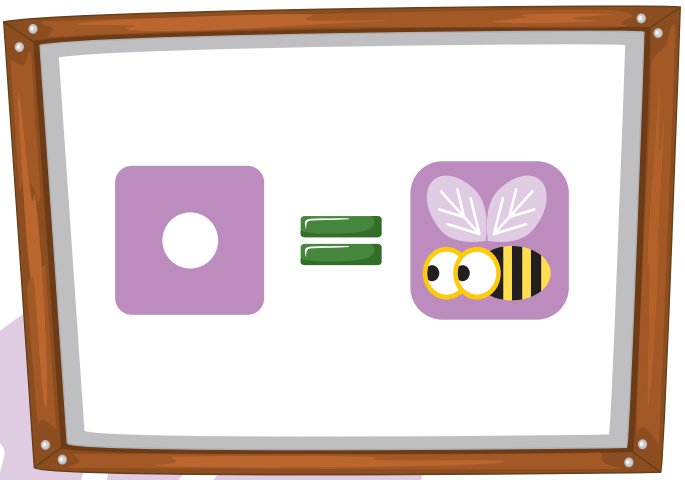

1

Colorie les images qui représentent le même nombre que la carte :

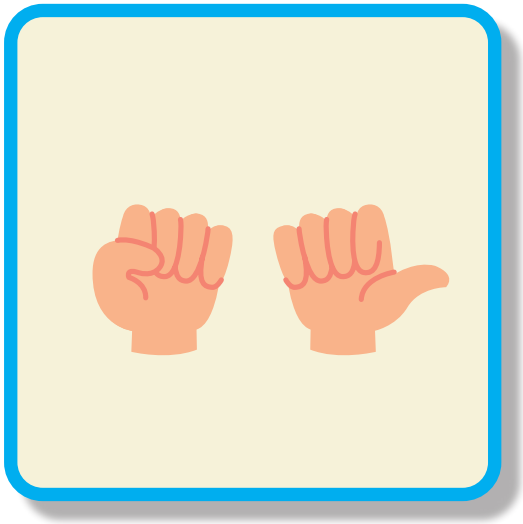

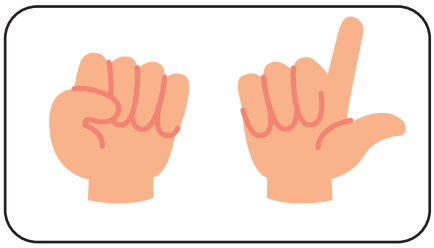

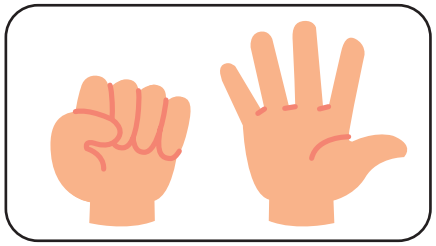

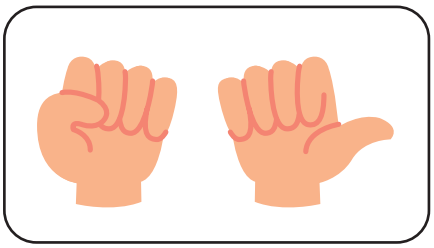

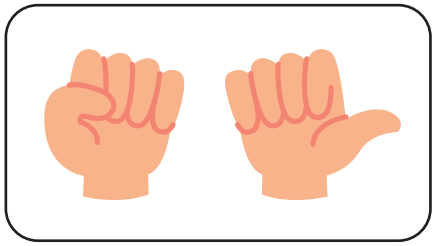

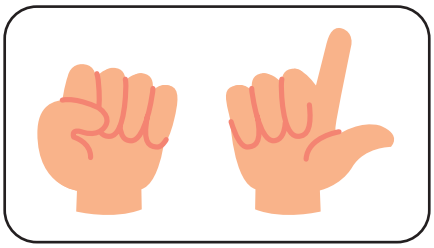

Entoure les dés de valeur 2 :

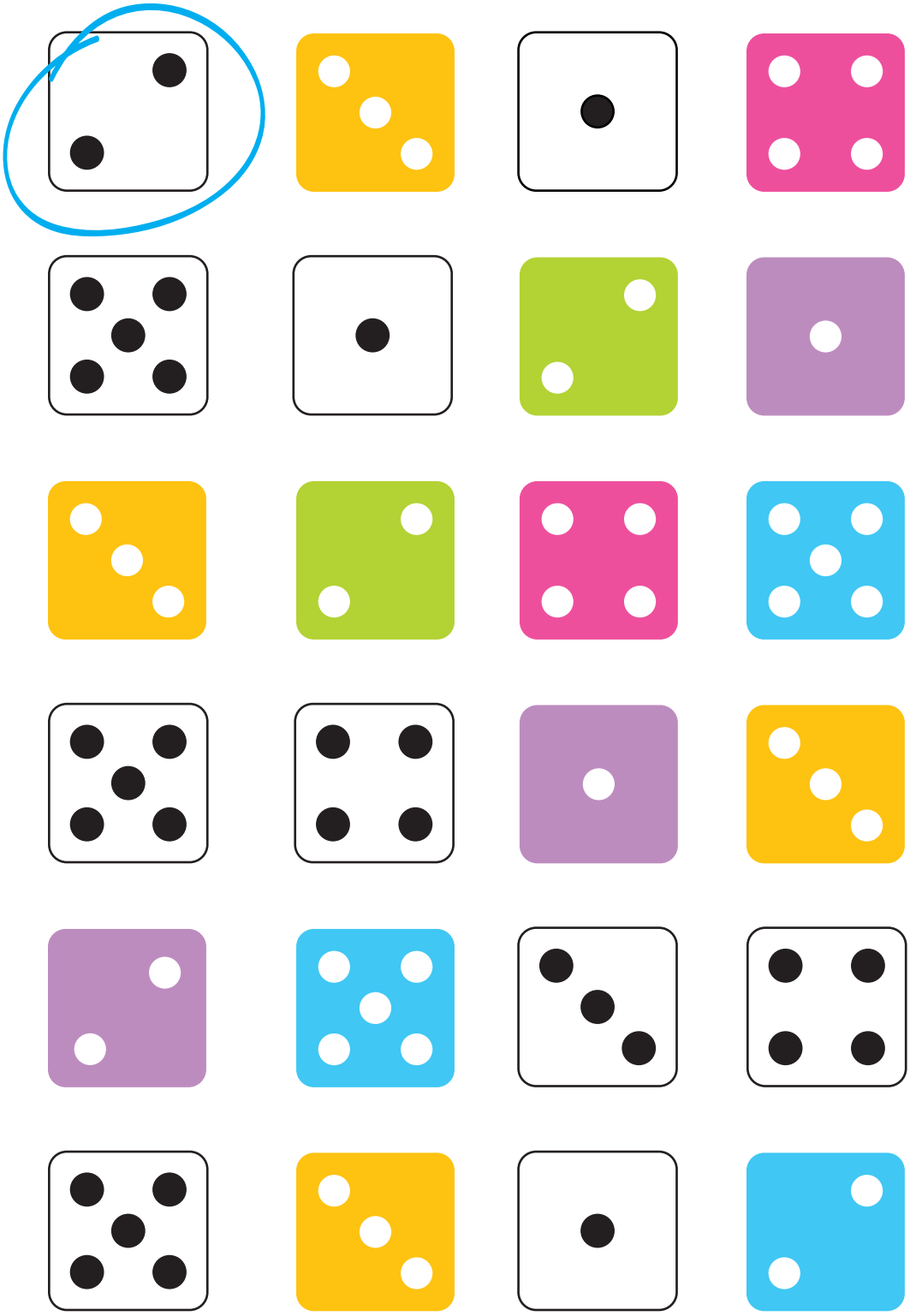

Entoure toutes les cartes qui correspondent à 3 :

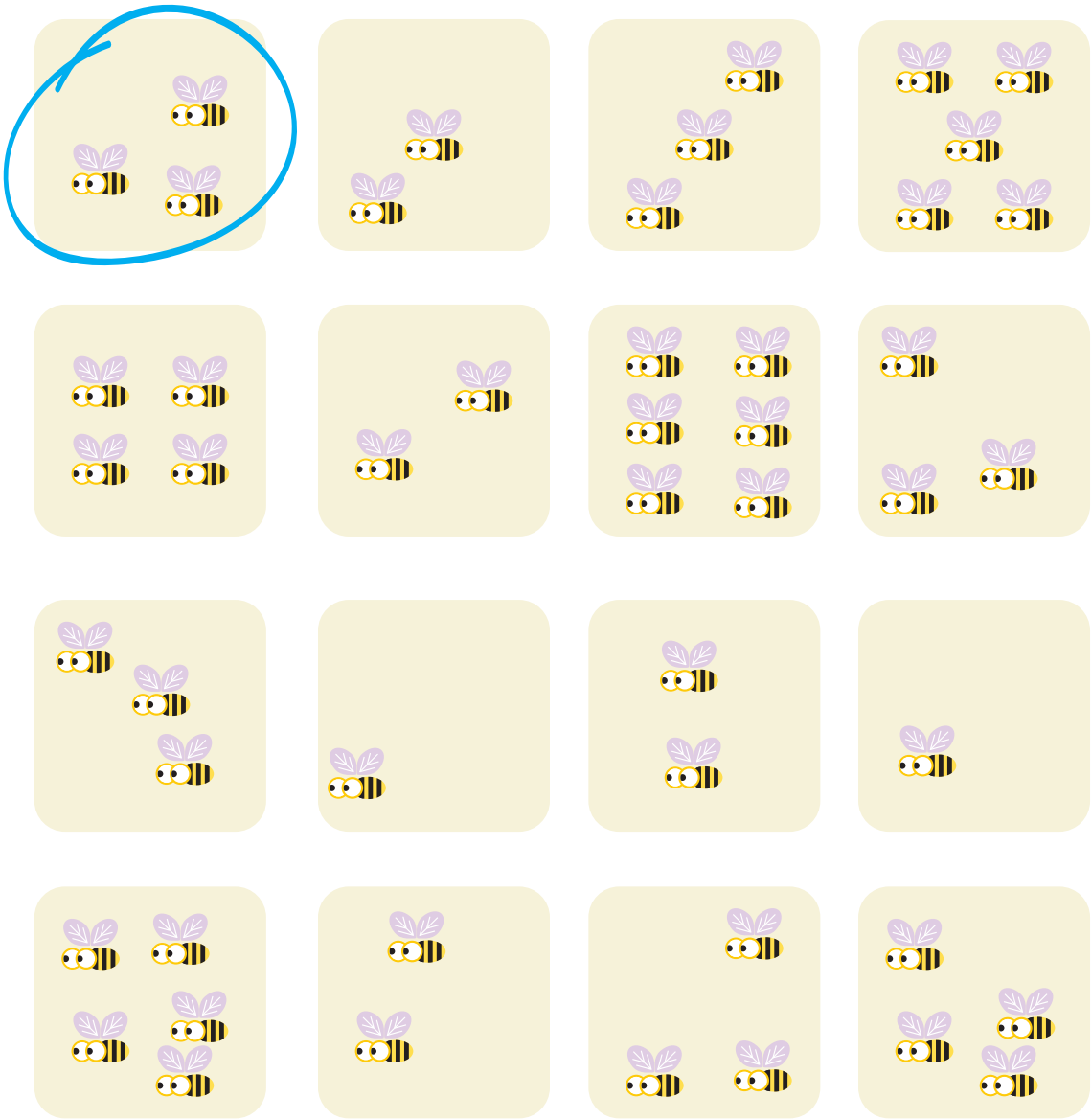

Entoure toutes les cartes qui correspondent à 4 :

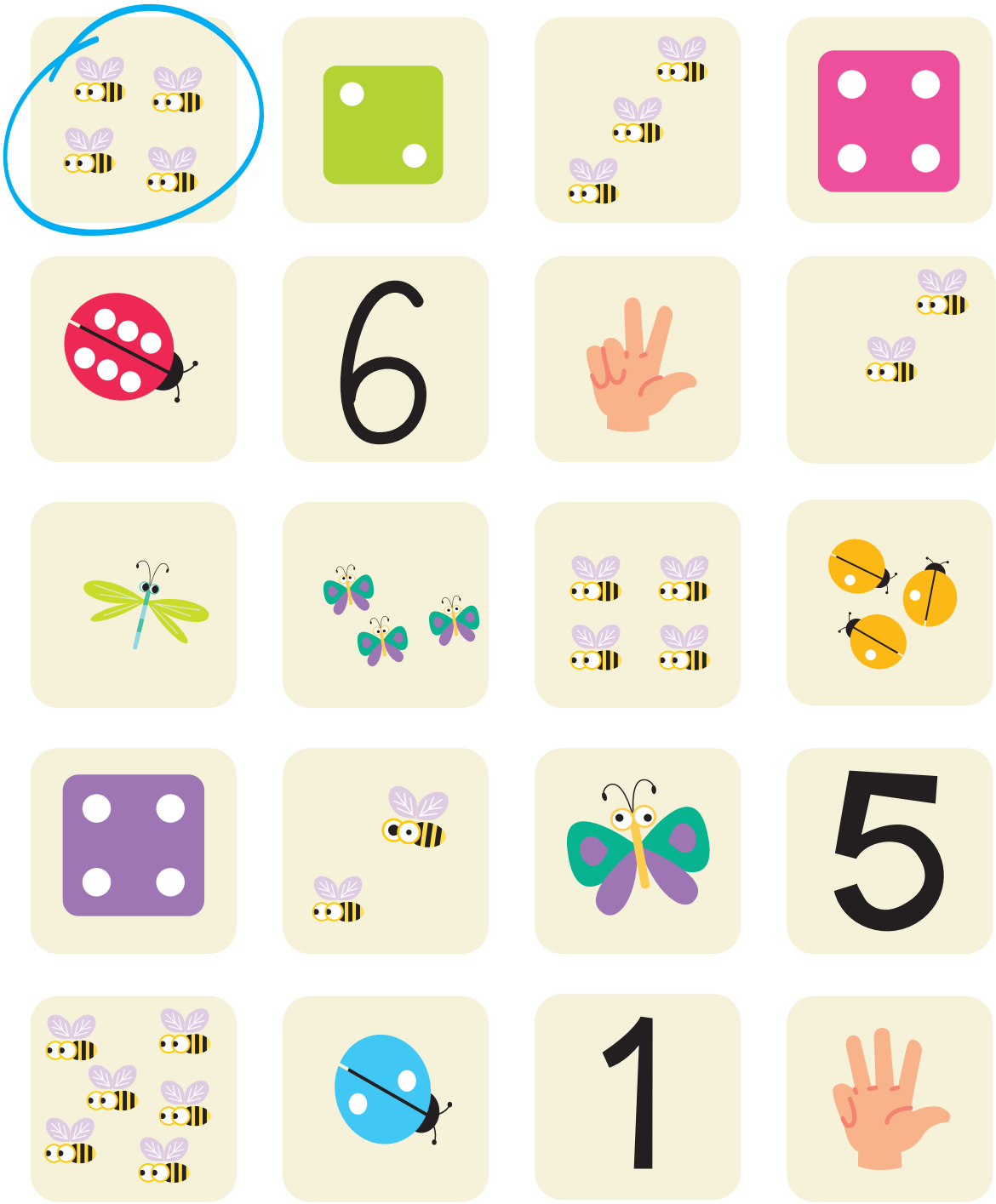

Entoure les dés de valeur 5 :

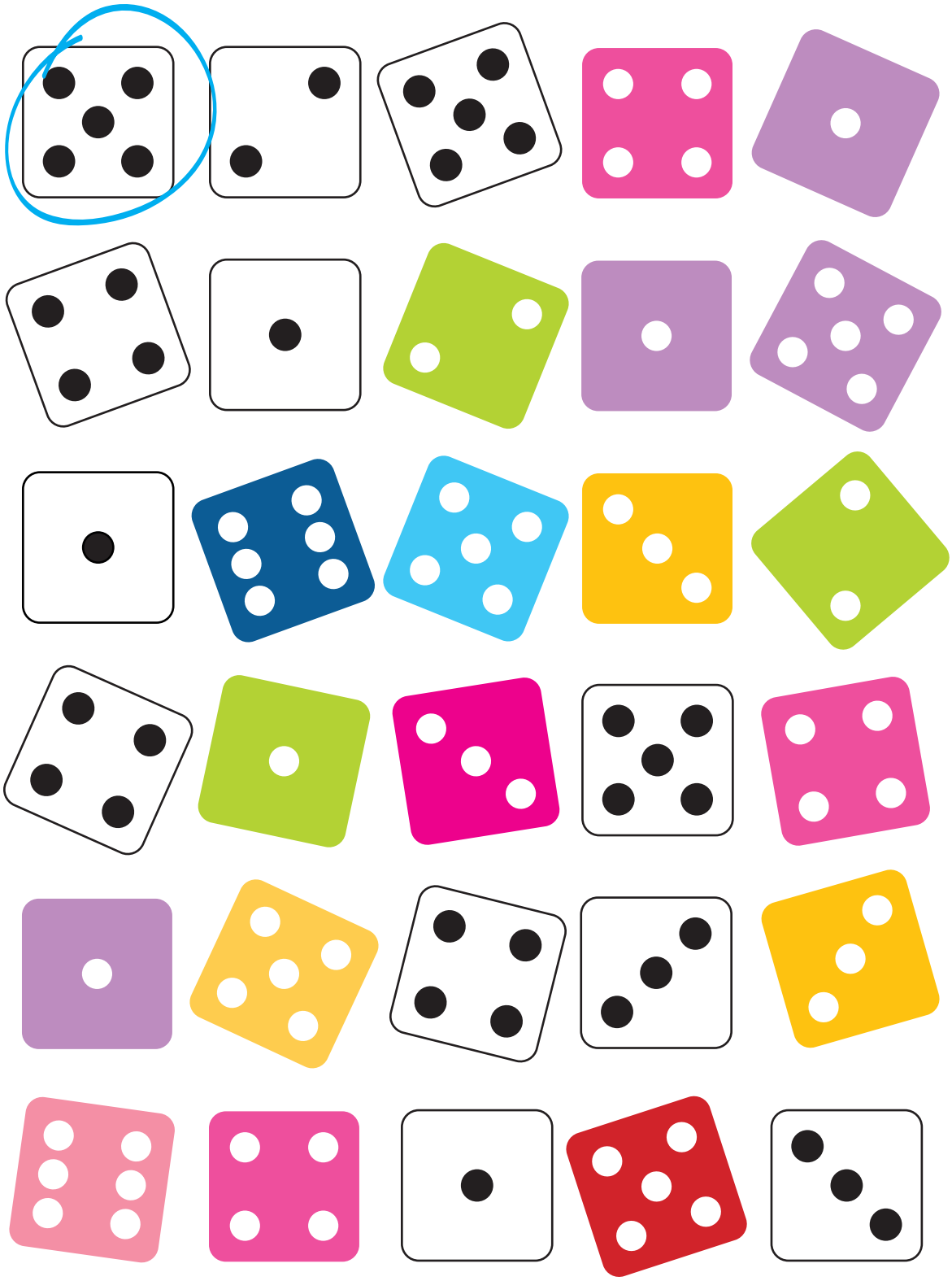

Trace le chemin de la Coccinelle. Elle suit les dés qui ont 6 points :

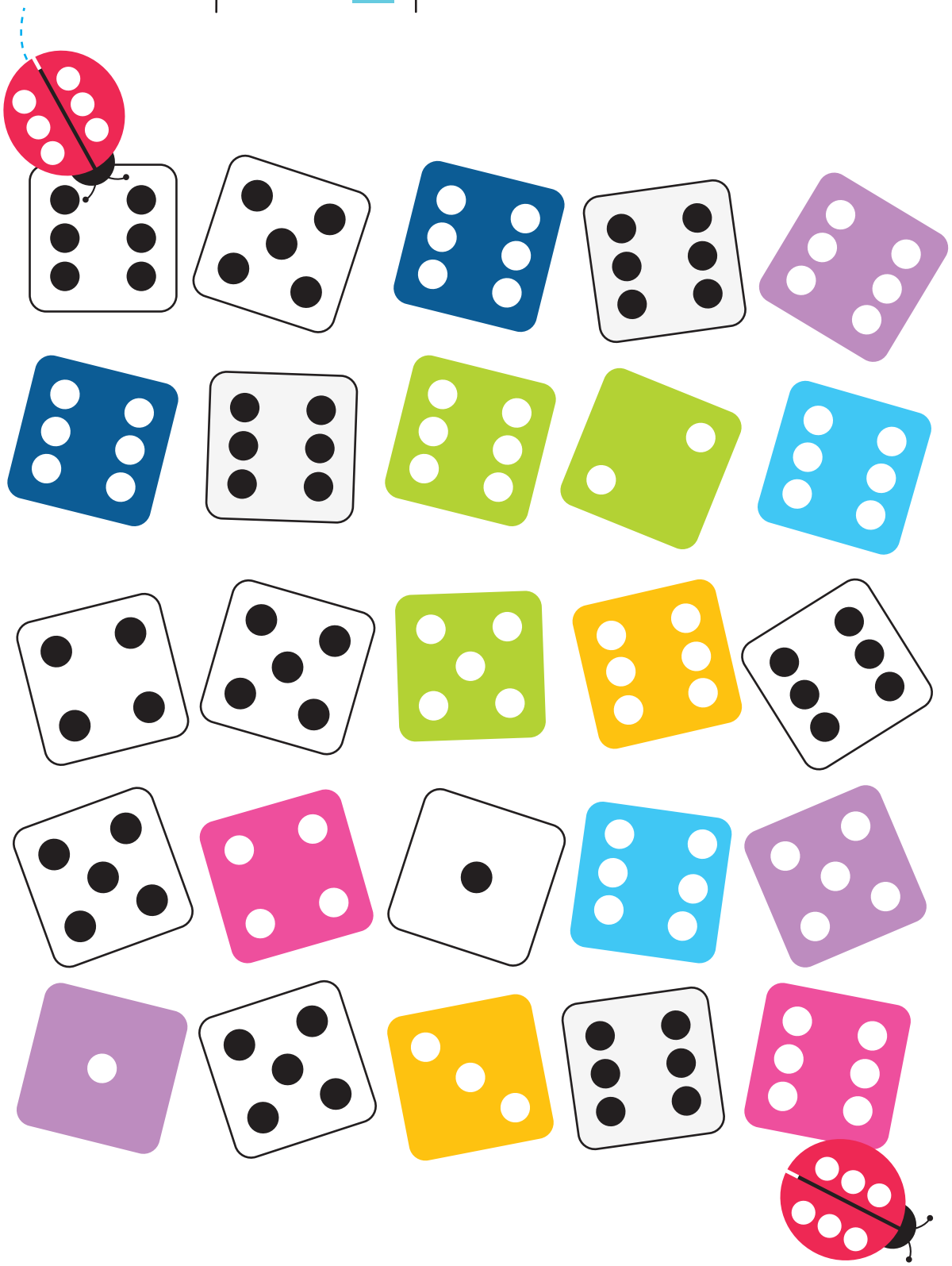

Suites

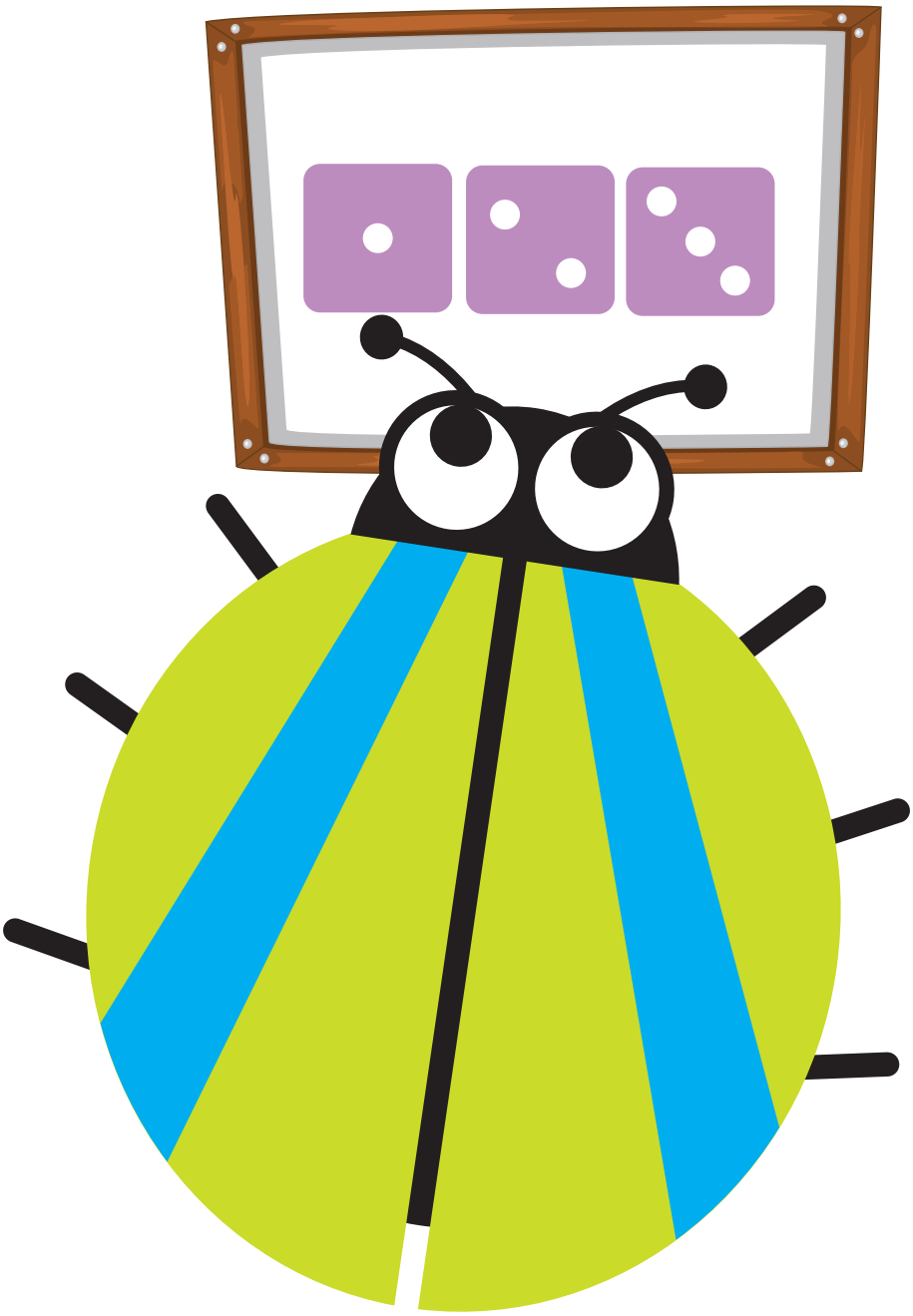

PS

Entoure la suite correcte :

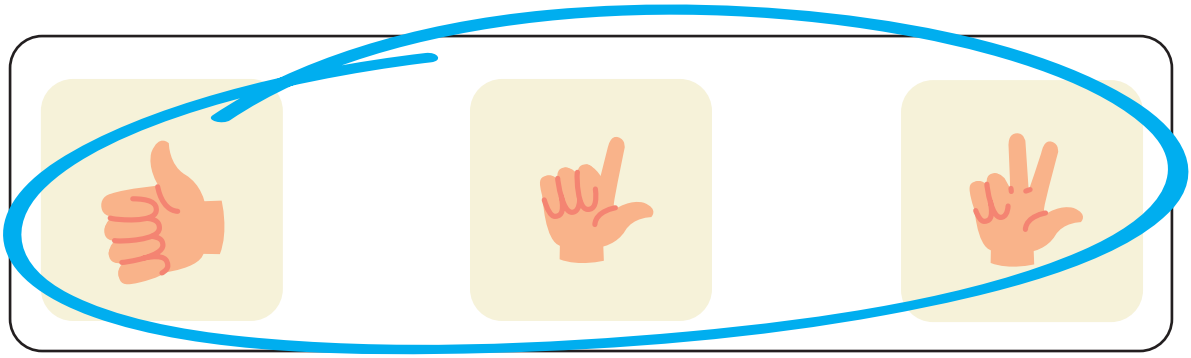

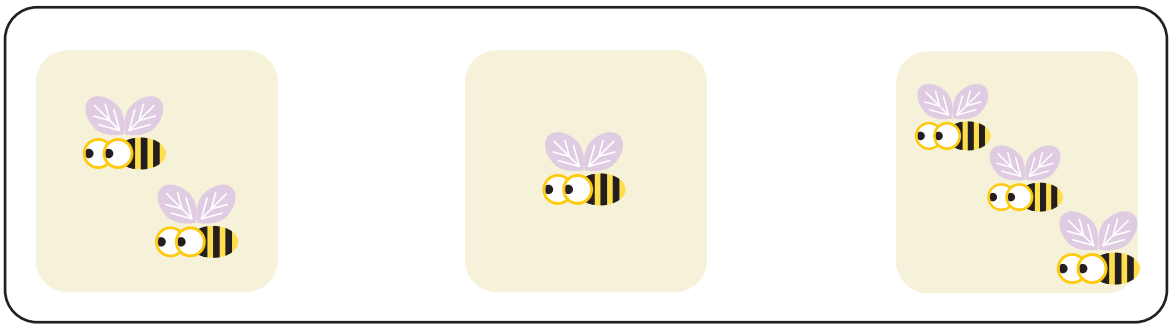

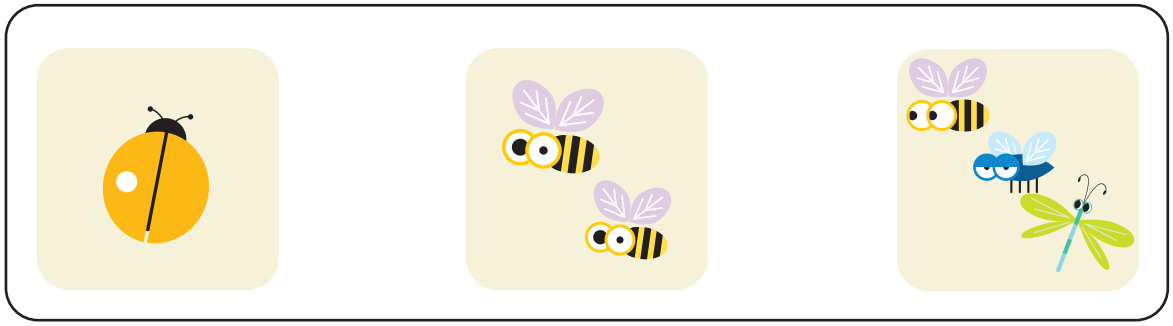

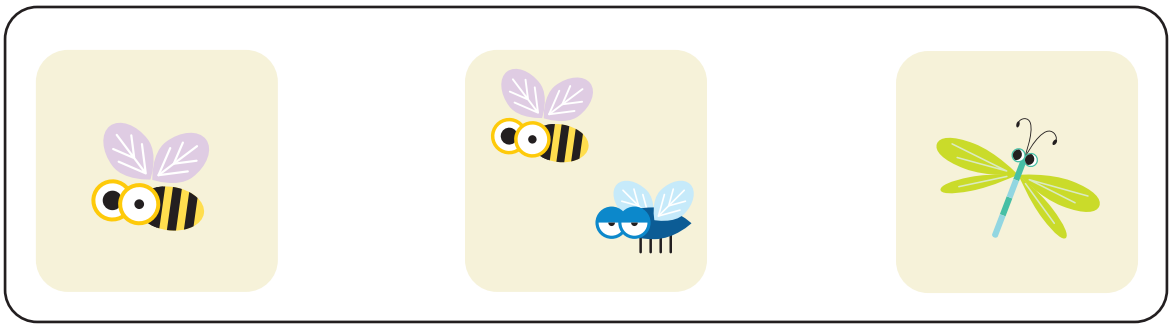

Comparaisons

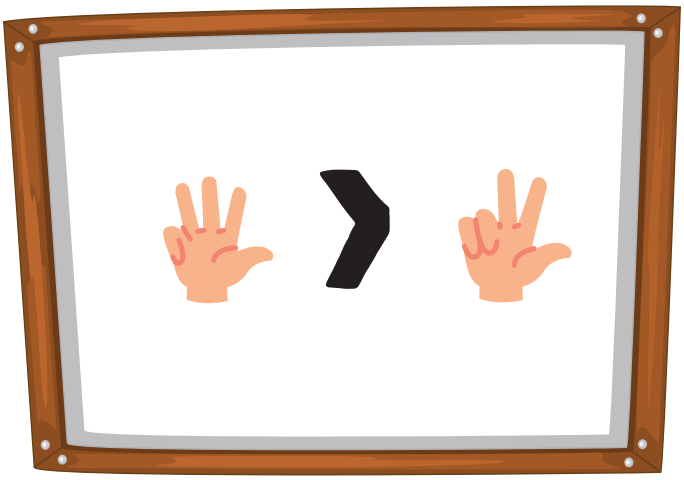

MS

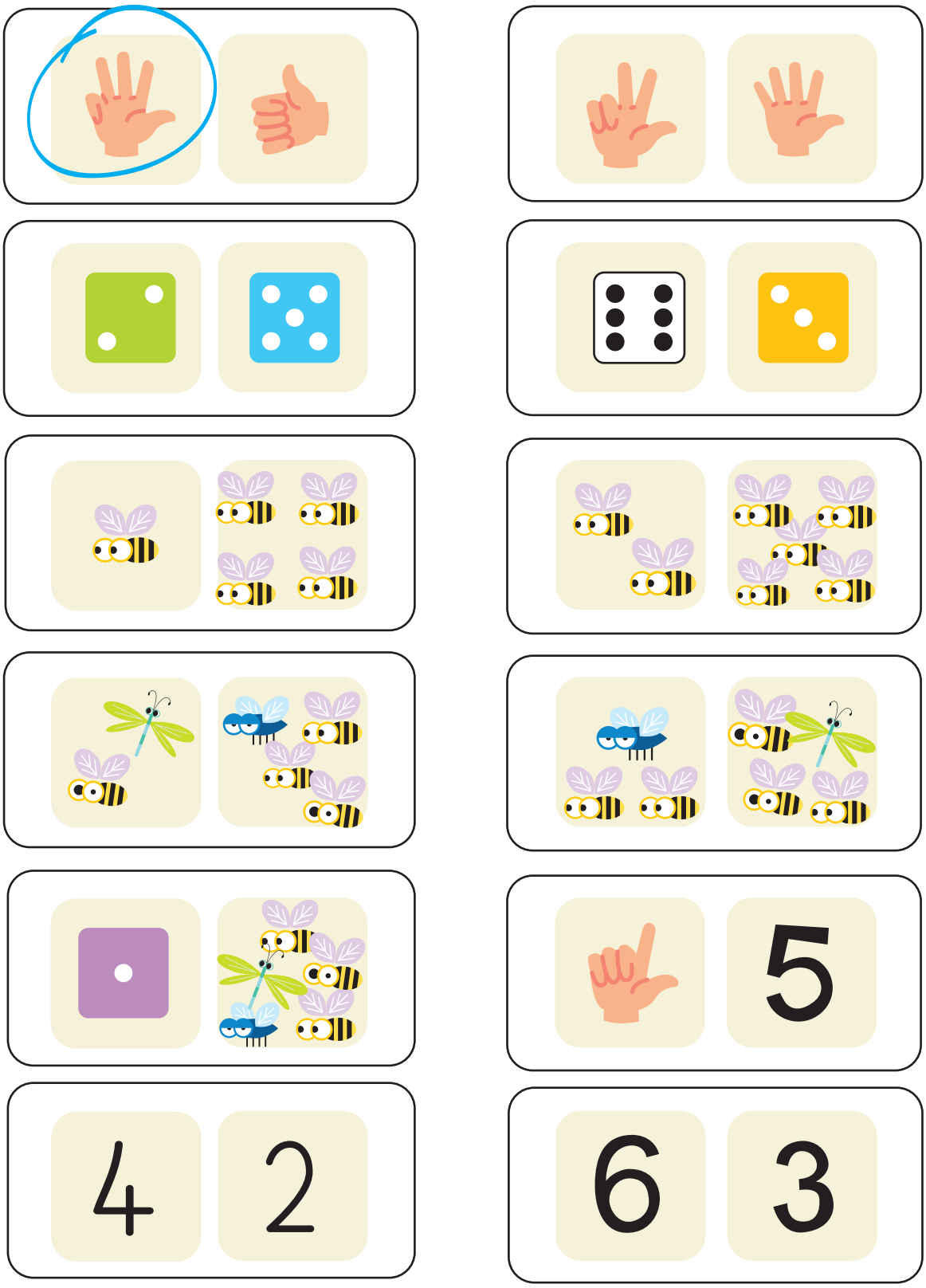

Entoure la plus grande quantité :

Additions jusqu'à 6

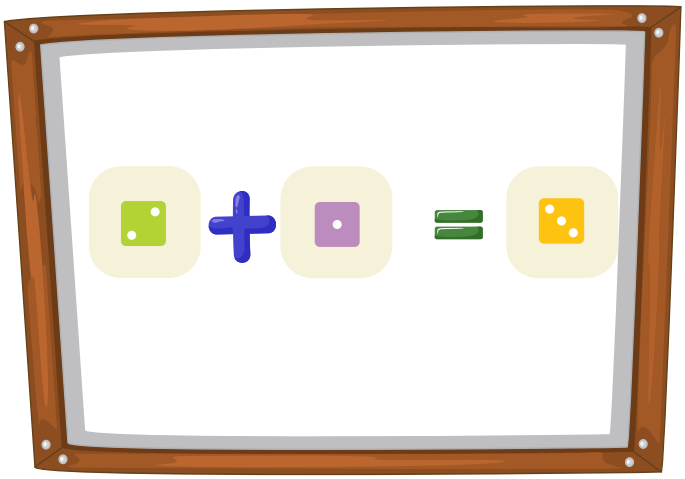

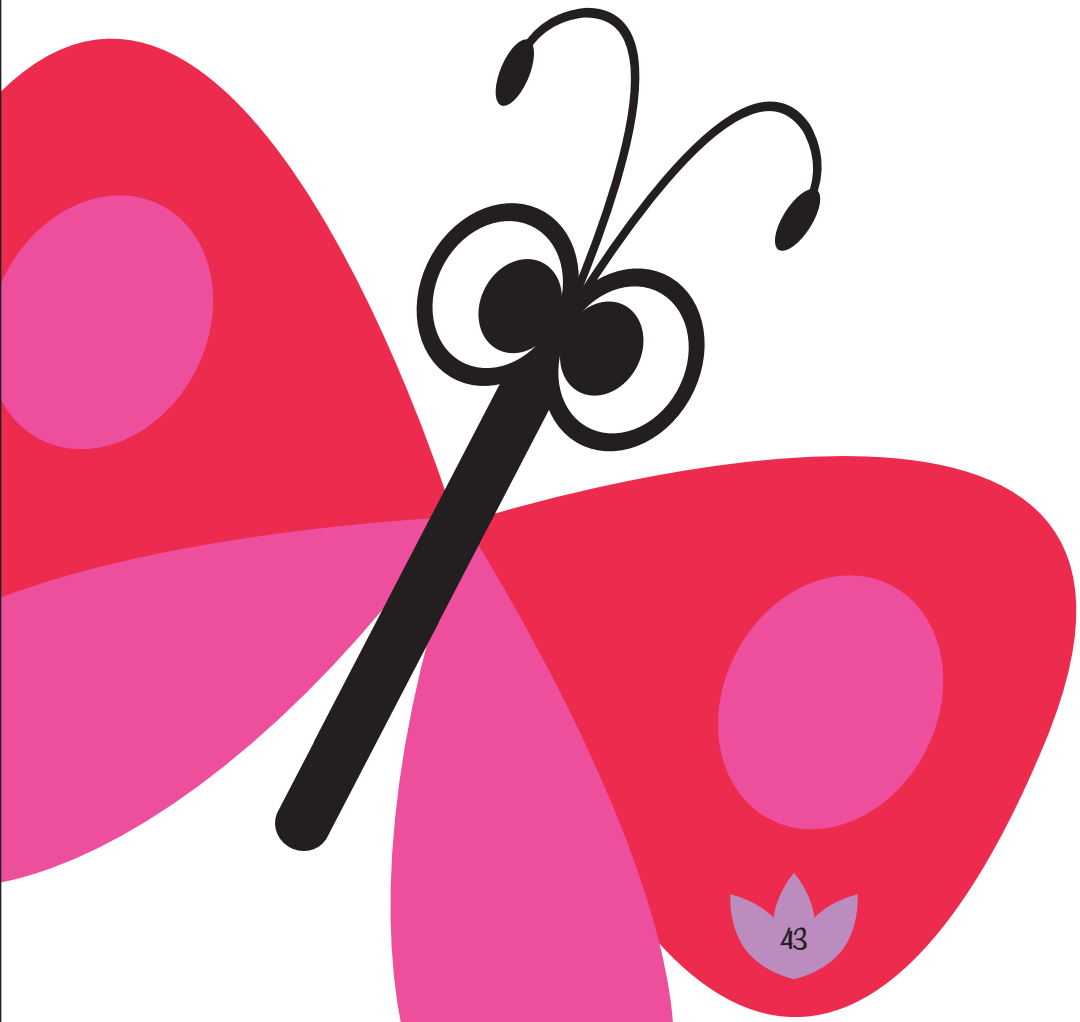

MS

Entoure la bonne réponse :

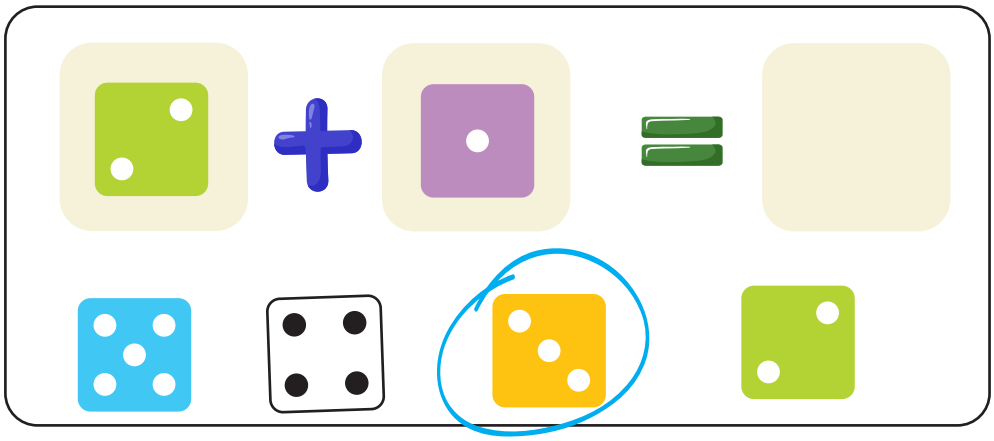

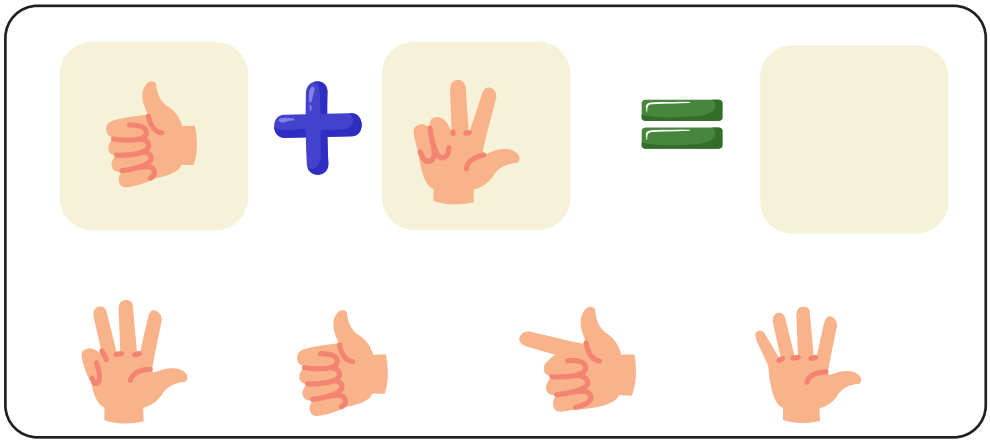

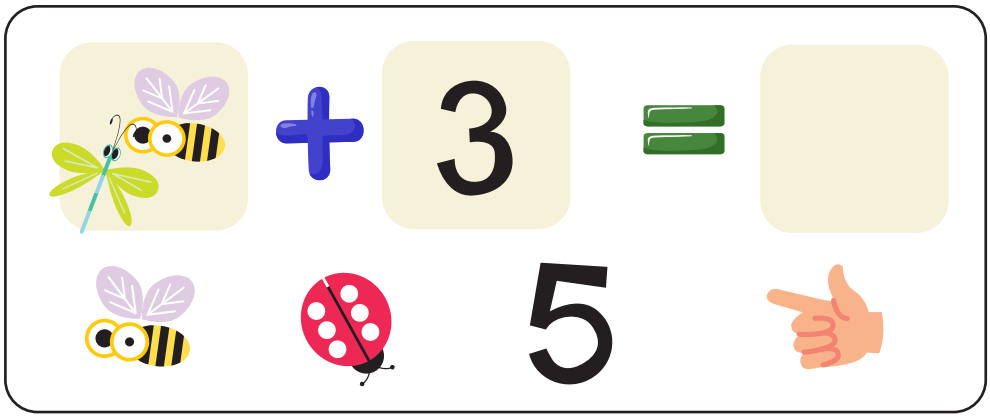

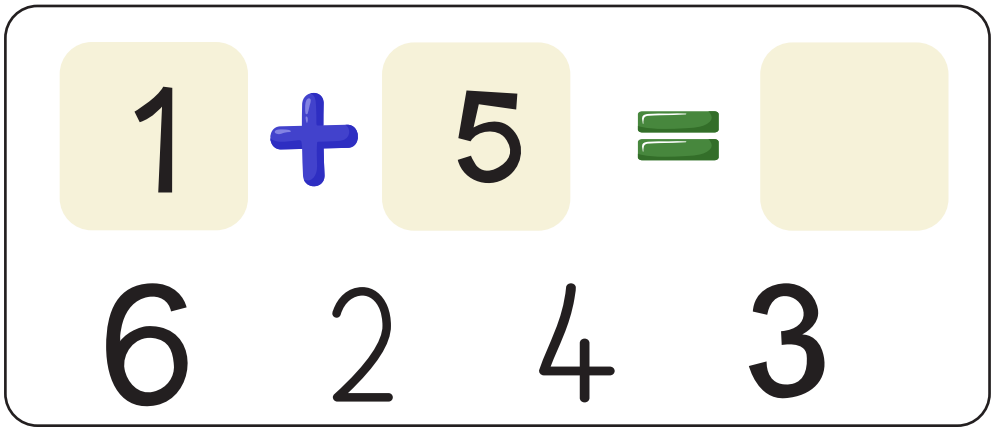

Ordinal

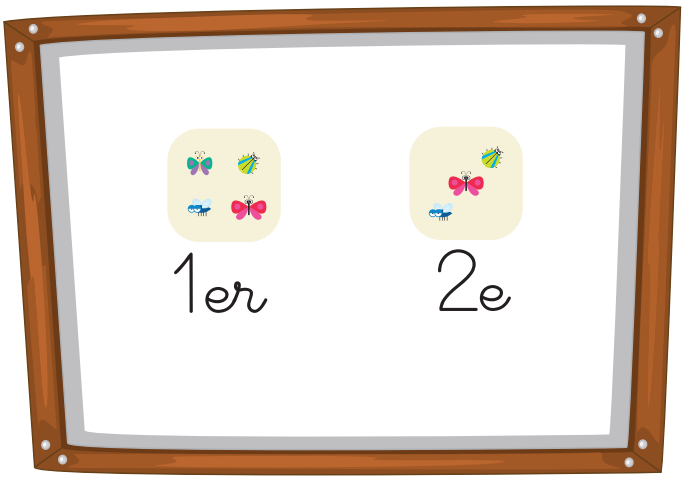

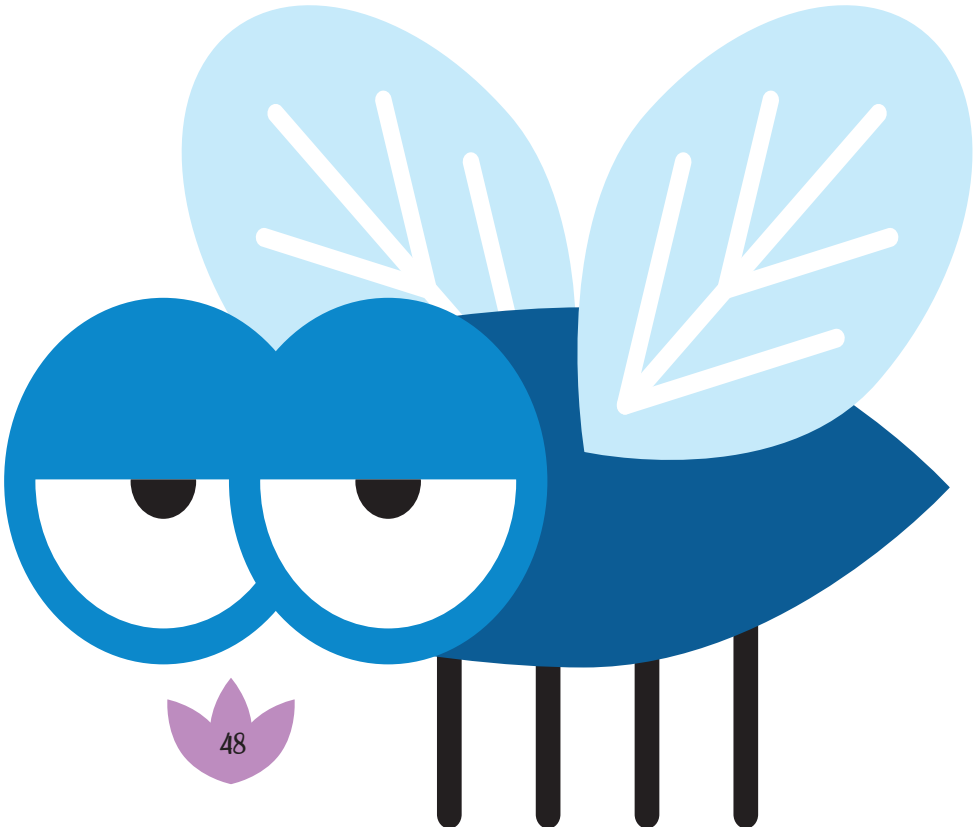

PS

Classe les coccinelles de celle qui a le plus de points à celle qui en a le moins. Entoure sa position.

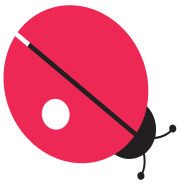

1 2 3

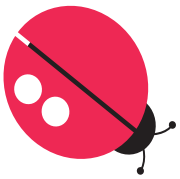

1 2 3

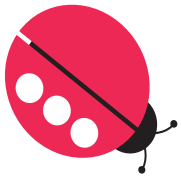

1 2 3

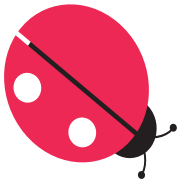

1 2 3

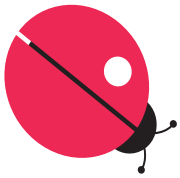

1 2 3

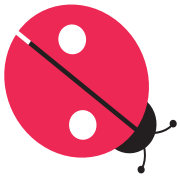

1 2 3

Écriture des chiffres

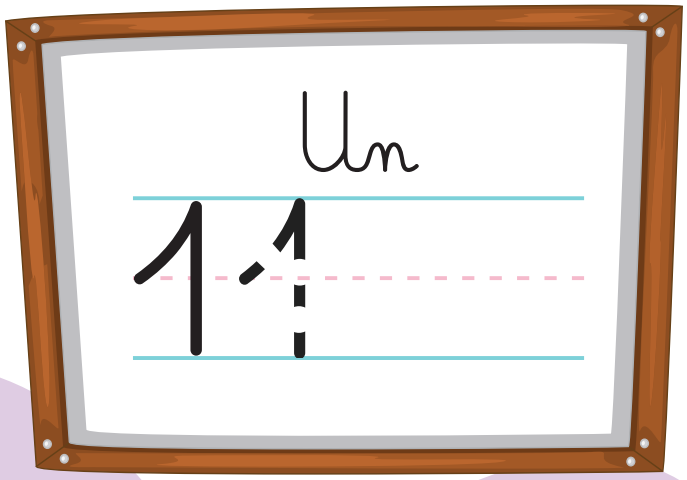

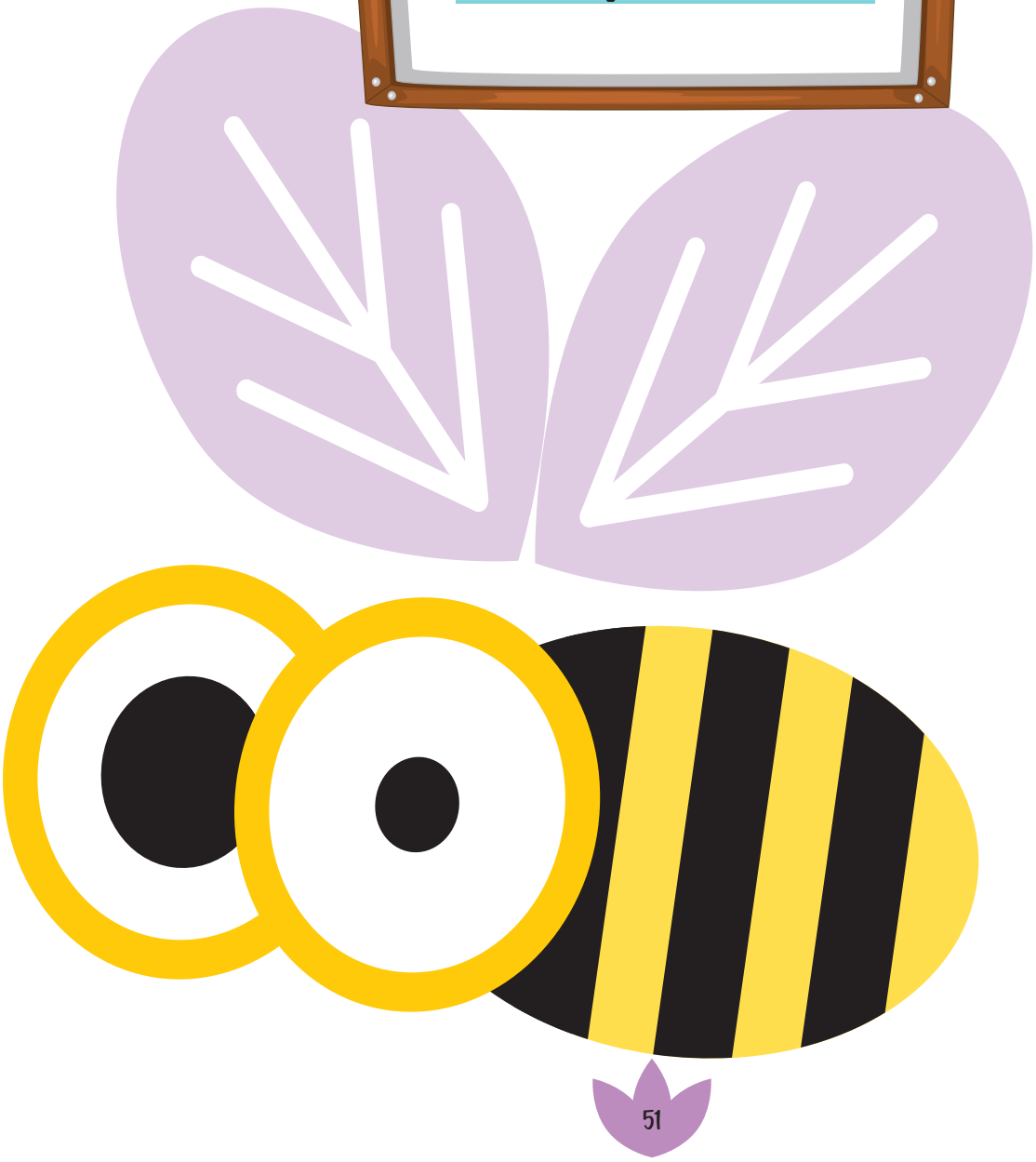

3

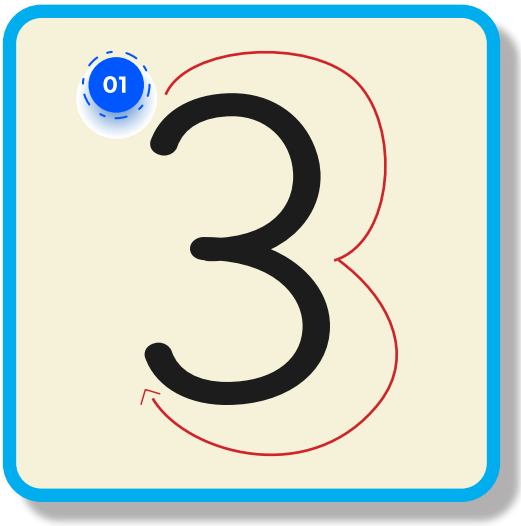

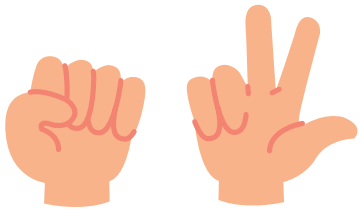

3

3

3